naam

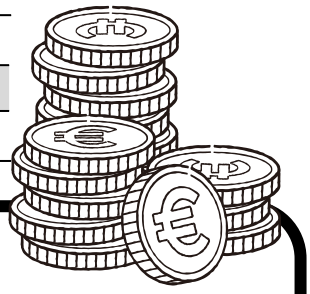

EUROMUNTEN

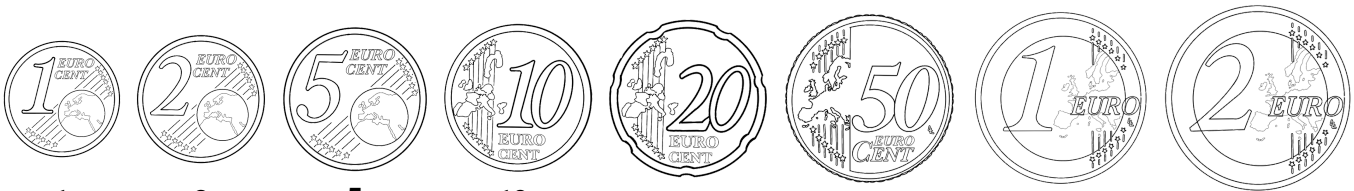

1 eurocent < 2 eurocent < 5 eurocent < 10 eurocent < 20 eurocent < 50 eurocent < 1 euro €1 < 2 euro €2

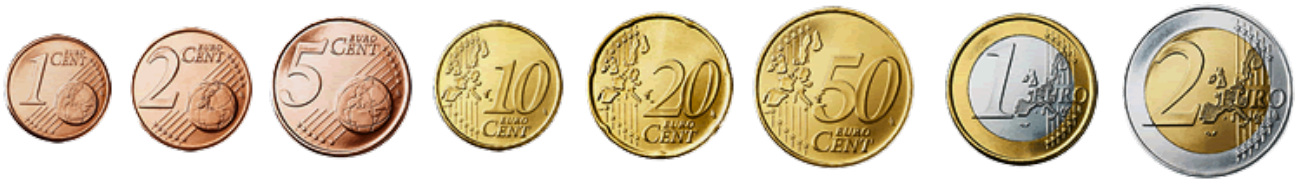

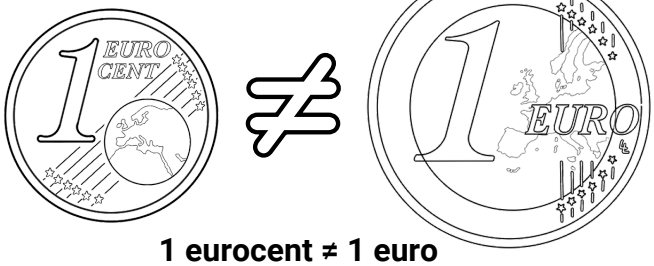

1 eurocent ≠ 1 euro

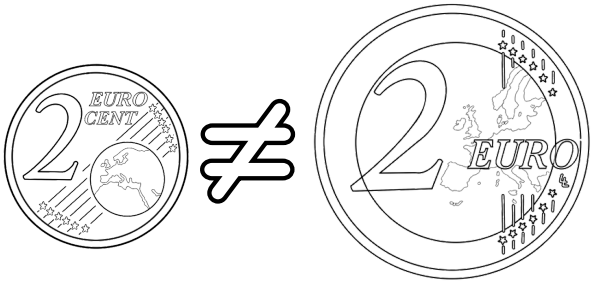

2 eurocent ≠ 2 euro

100 keer 1 eurocent is gelijk aan 1 euro

vul in met > of <

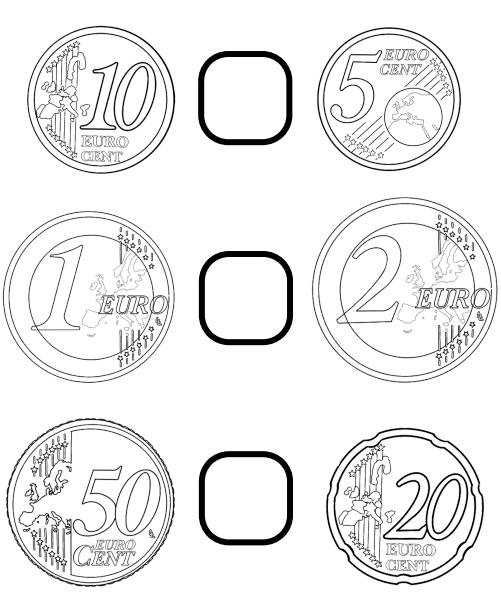

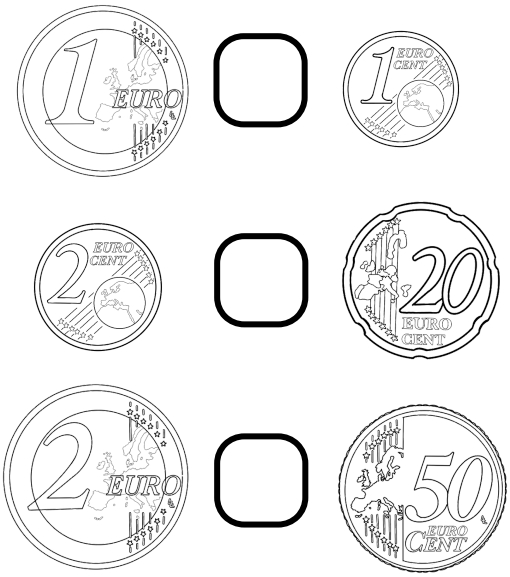

naam

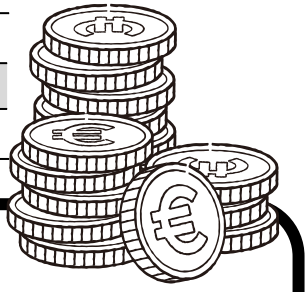

EUROMUNTEN

wat is het euroteken? omkring het

+ > - = € < ≠

vul in met > of <

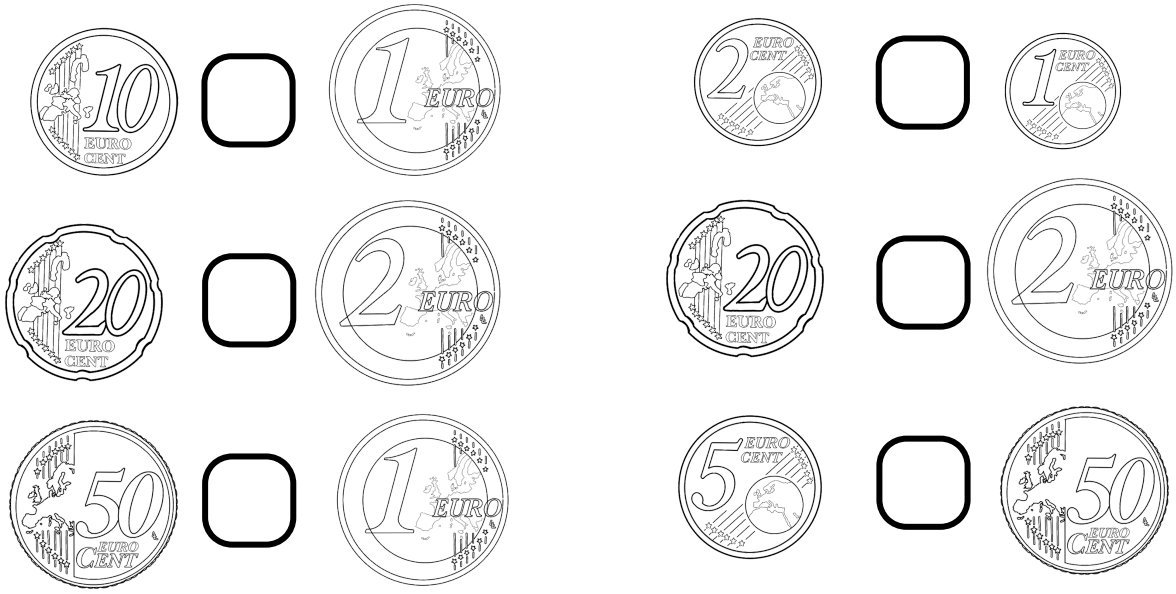

kruis de juiste waarde aan

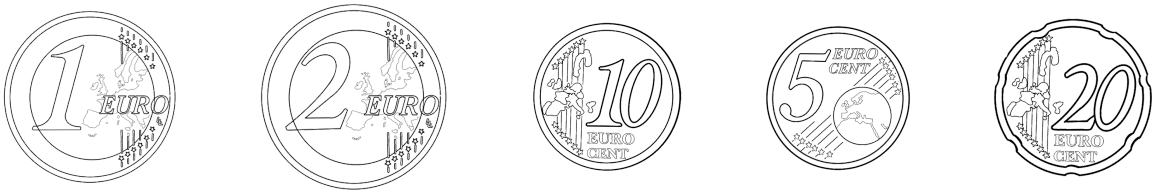

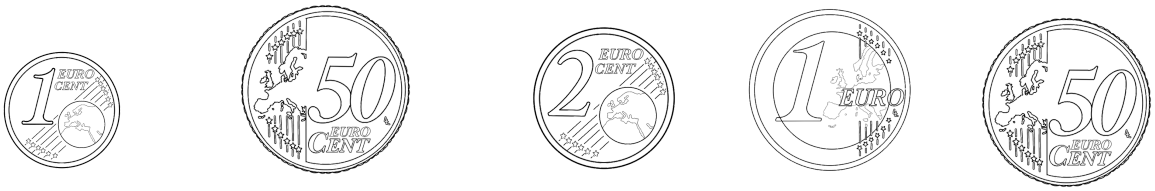

- ☐ 1 cent
- ☐ € 1

- ☐ € 2
- ☐ 2 cent

- ☐ 10 cent
- ☐ € 10

- ☐ € 5
- ☐ 5 cent

- ☐ € 20
- ☐ 20 cent

- ☐ 1 cent
- ☐ 1 euro

- ☐ 50 euro
- ☐ 50 cent

- ☐ 2 eurocent
- ☐ 2 euro

- ☐ 1 eurocent
- ☐ 1 euro

- ☐ € 50
- ☐ 50 cent

naam

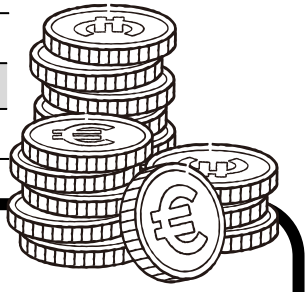

EUROMUNTEN

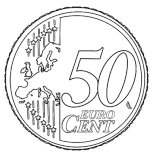

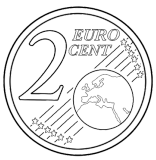

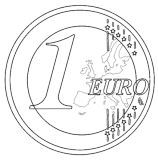

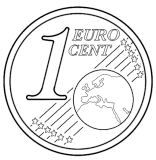

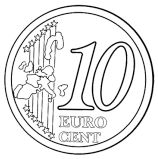

wat heeft de <u>meeste</u> waarde?

kruis aan

☐ ☐ ☐ ☐ ☐

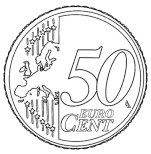

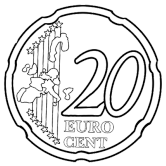

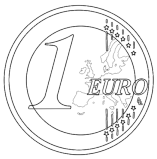

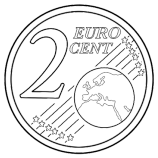

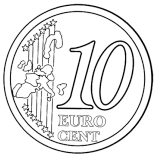

wat heeft de <u>minste</u> waarde?

kruis aan

☐ ☐ ☐ ☐ ☐

verbind de waarde met de juiste munt.

1 eurocent	2 eurocent	5 eurocent	10 eurocent	20 eurocent	50 eurocent	1 euro €1	2 euro €2

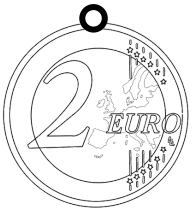

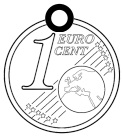

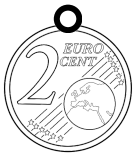

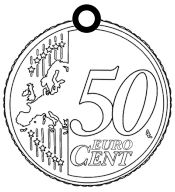

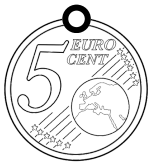

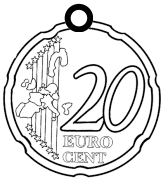

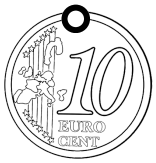

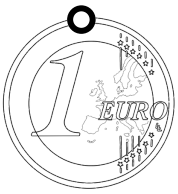

naam

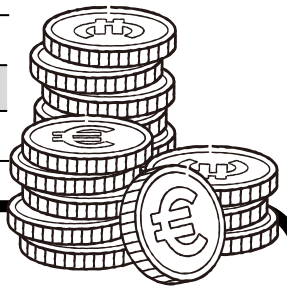

EUROMUNTEN

hoe kan je het betalen?

kruis aan

€ 3

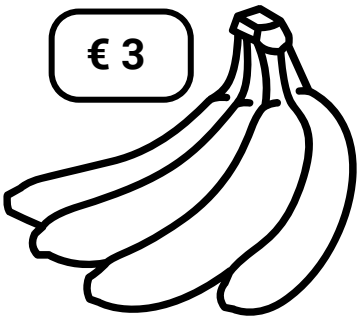

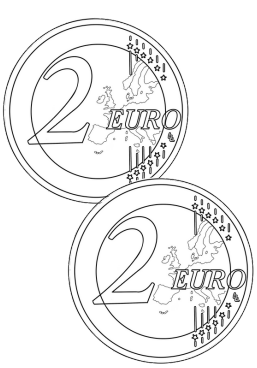

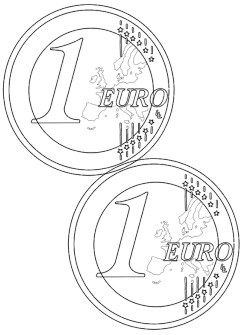

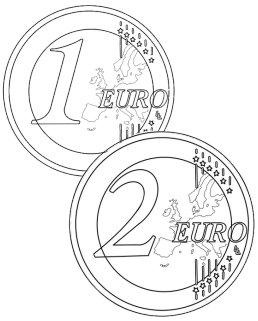

☐ ☐ ☐

€ 4

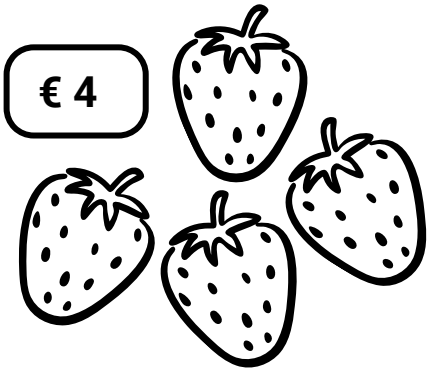

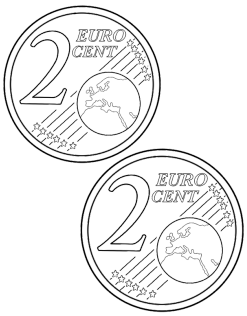

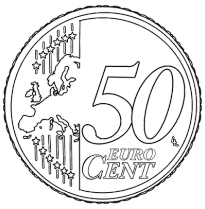

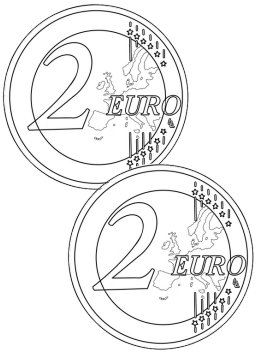

☐ ☐ ☐

€ 1

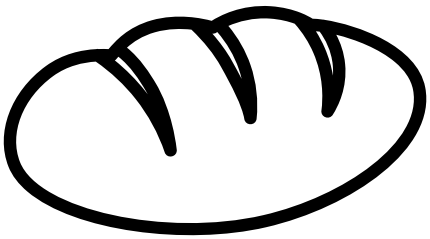

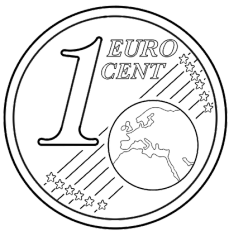

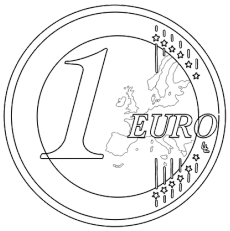

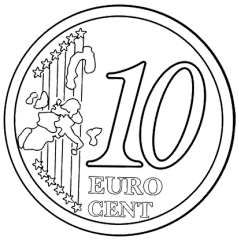

☐ ☐ ☐

naam

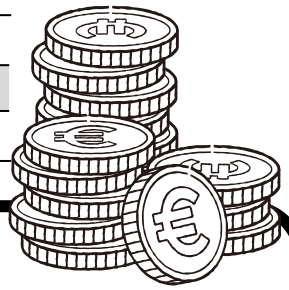

EUROMUNTEN

hoe kan je het betalen?

kruis aan

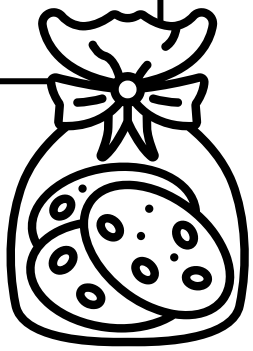

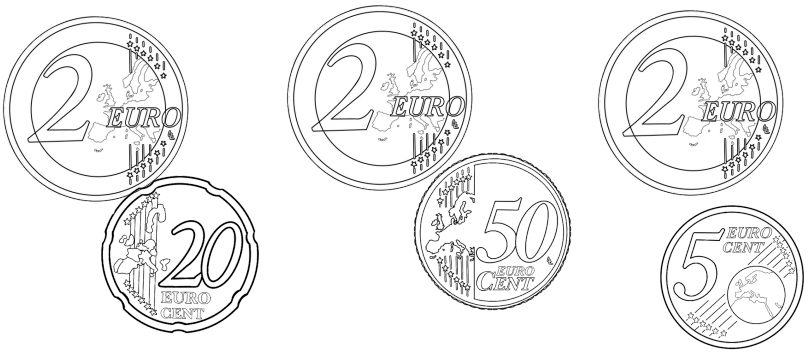

€2 en 50 cent
€2.50

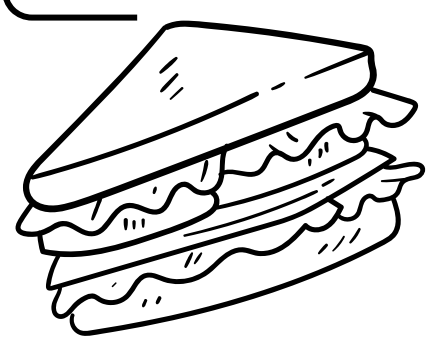

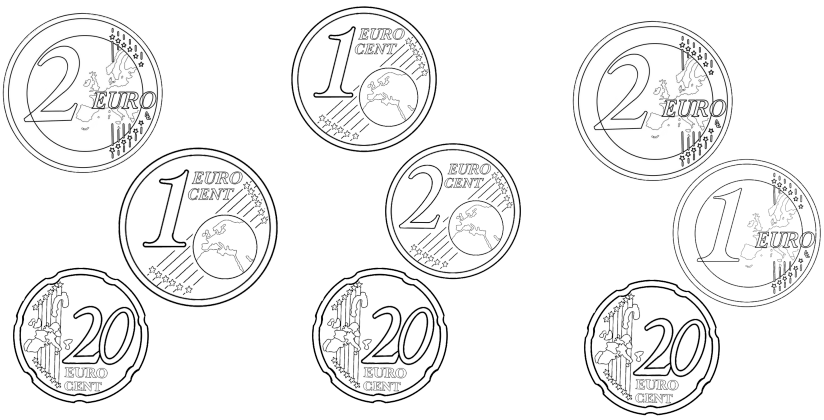

€3 en 20 cent
€3.20

€1 en 10 cent
€1.10

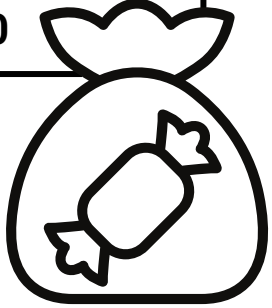

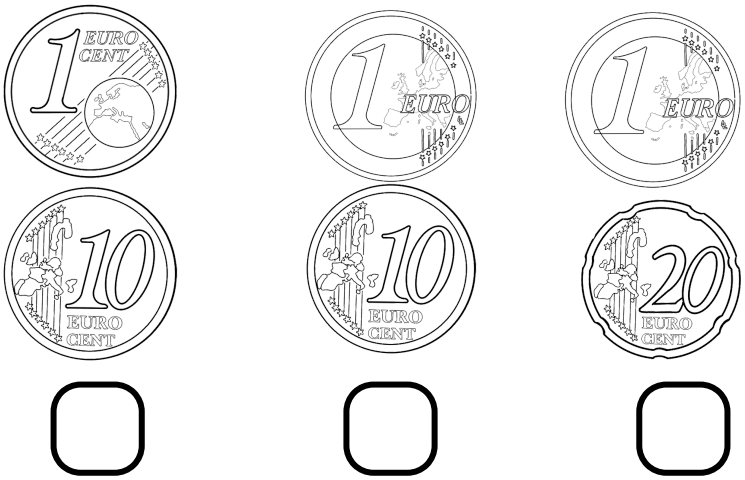

naam

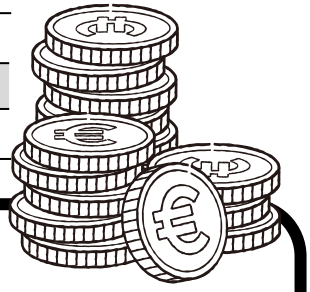

EUROMUNTEN

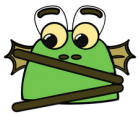

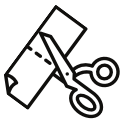

knip en plak

van meeste waarde naar minste

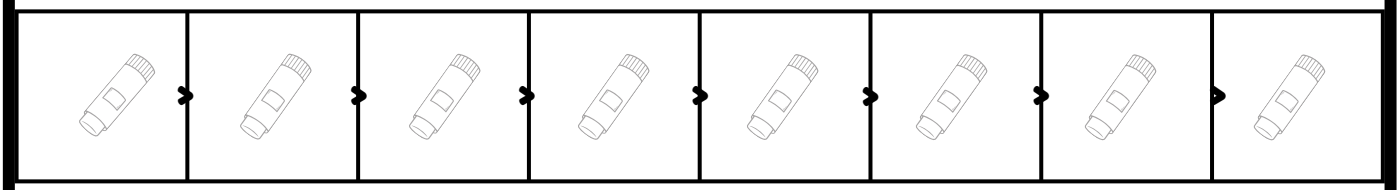

hoe kan je het betalen?

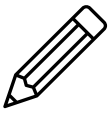

teken **of**

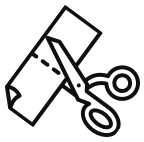

knip en plak

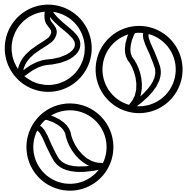

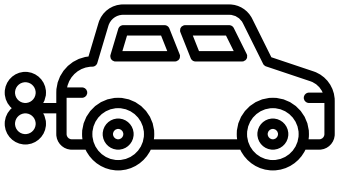

€1.10

1 euro en 10 cent

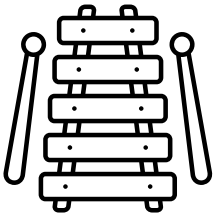

€3.20

3 euro en 20 cent

€4.15

4 euro en 15cent

bijlage voor knip en plak I zwart wit

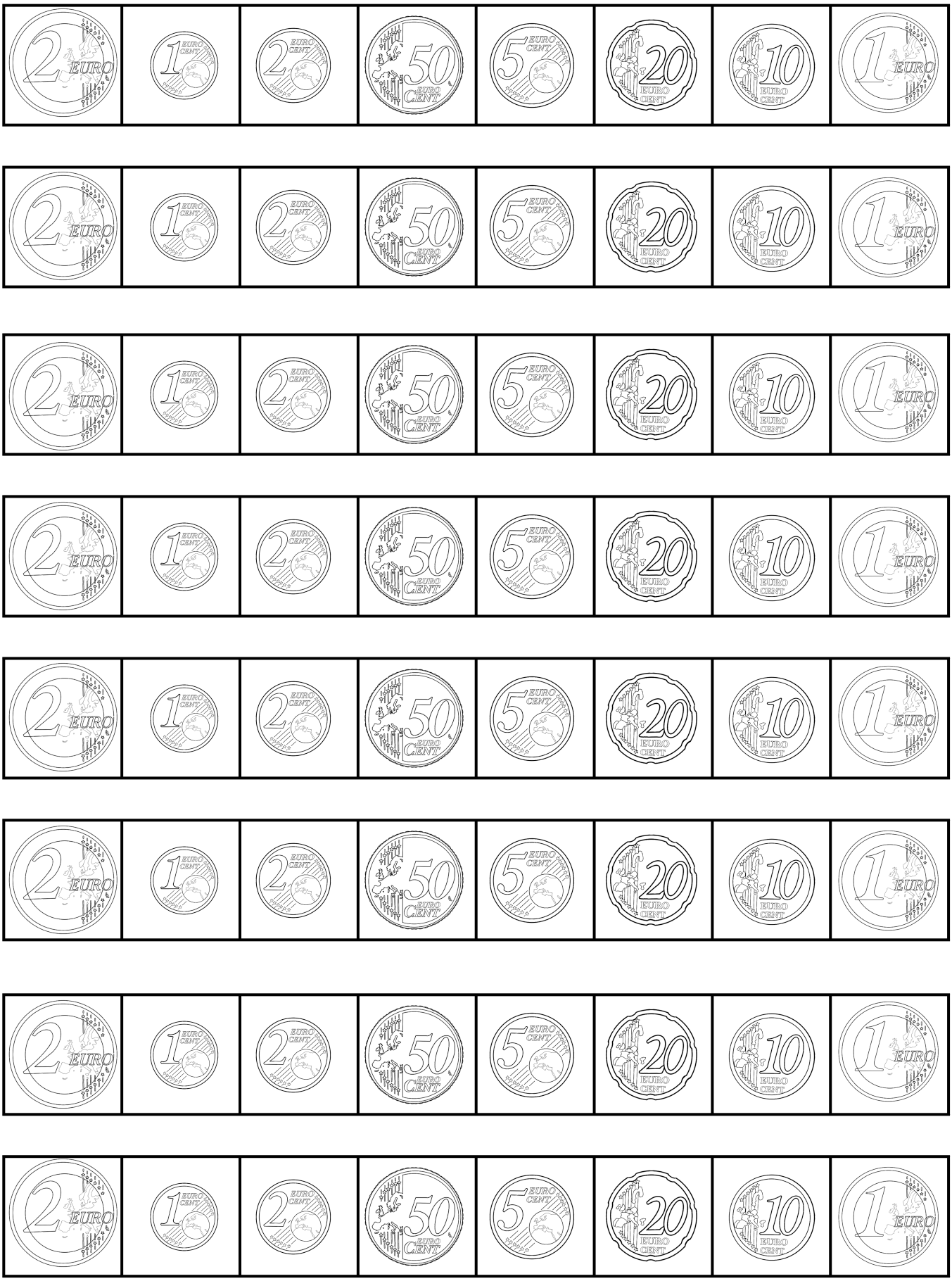

bijlage voor knip en plak I zwart wit

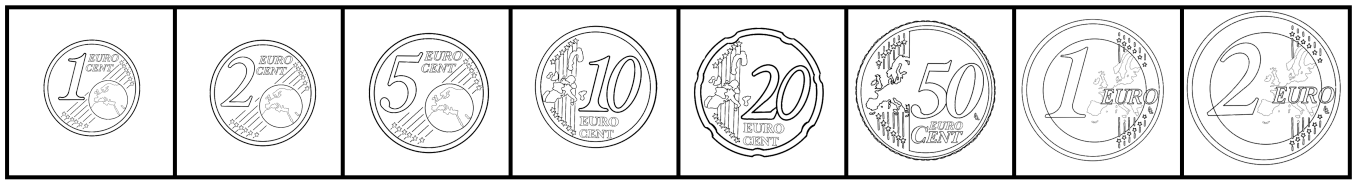

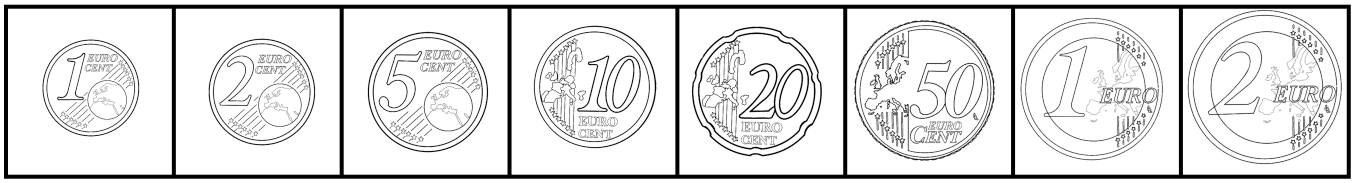

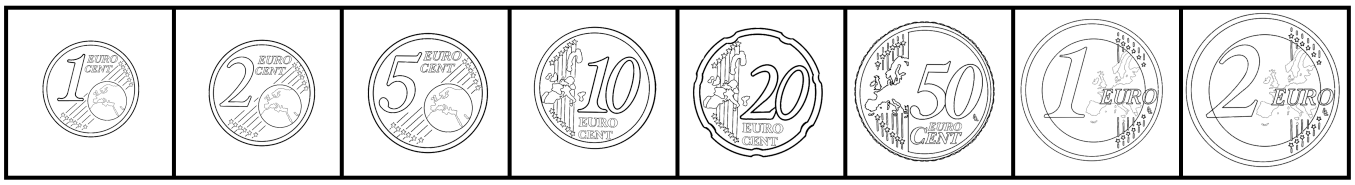

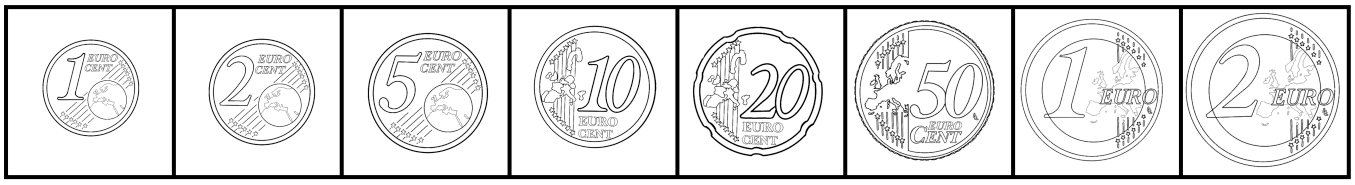

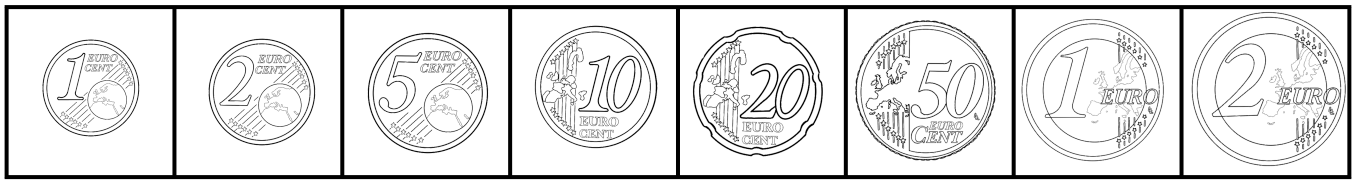

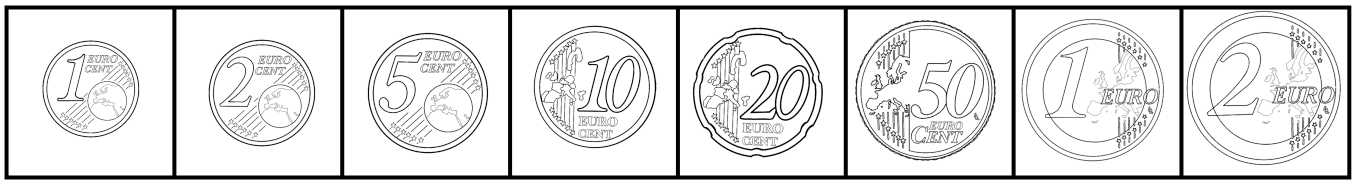

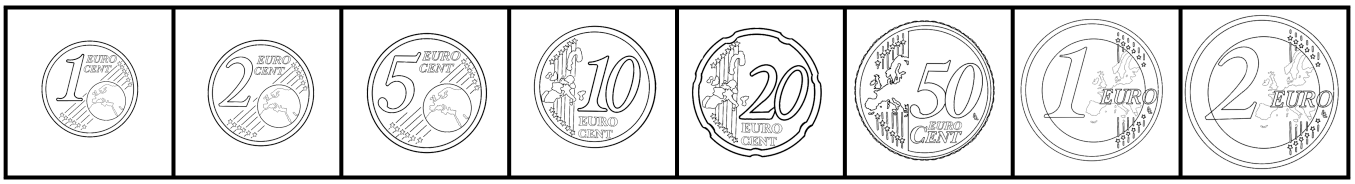

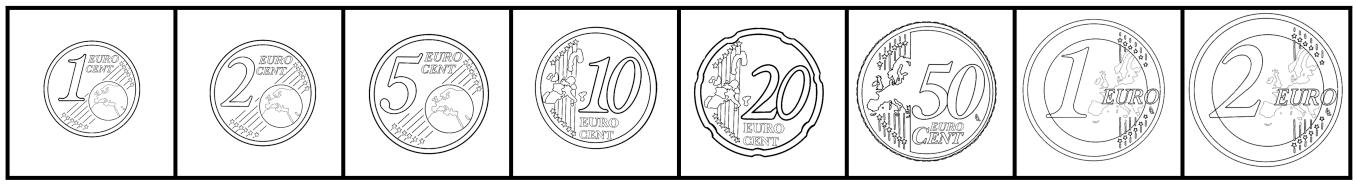

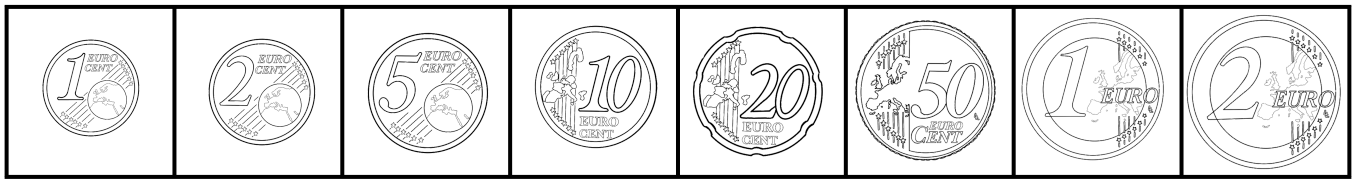

bijlage voor knip en plak I kleur

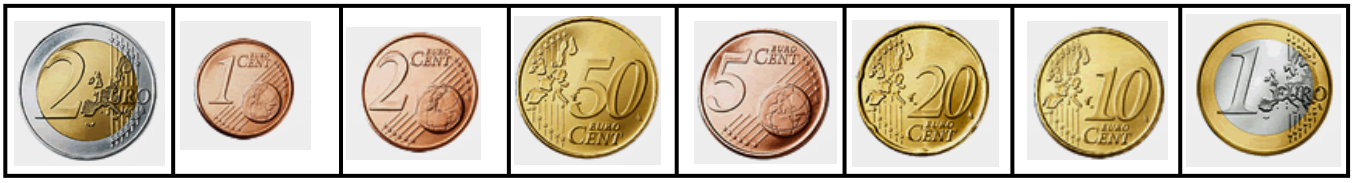

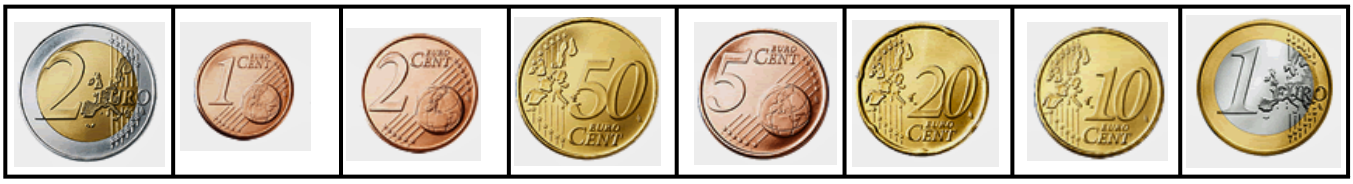

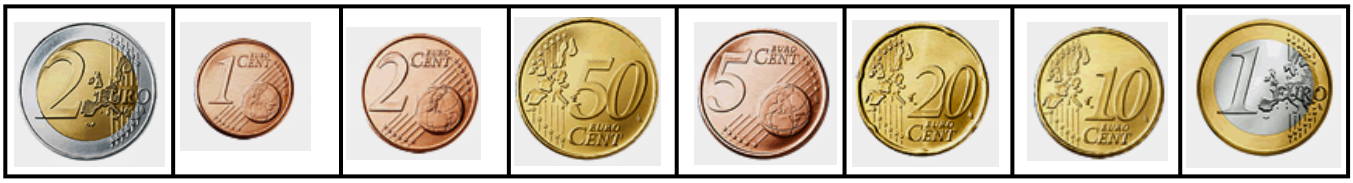

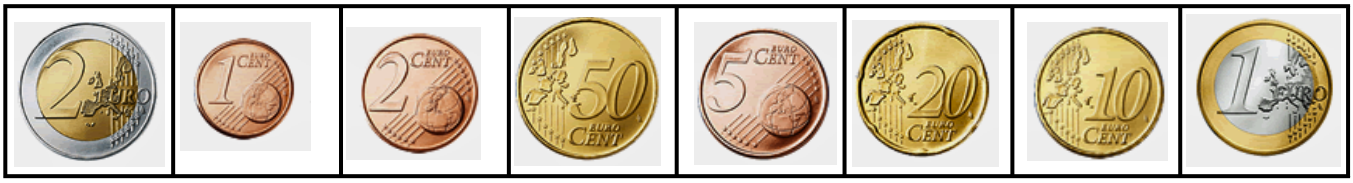

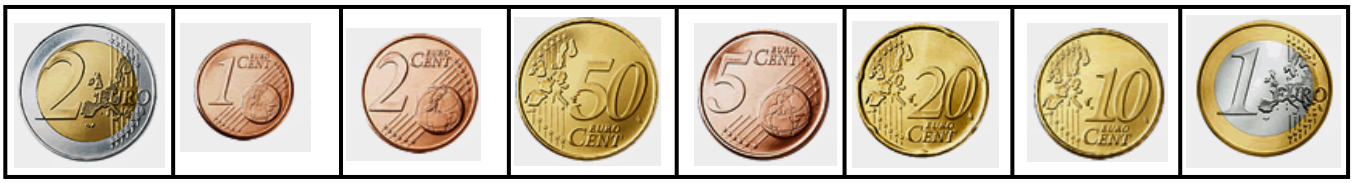

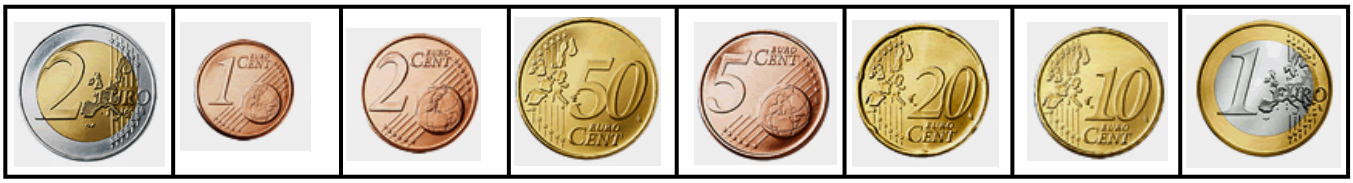

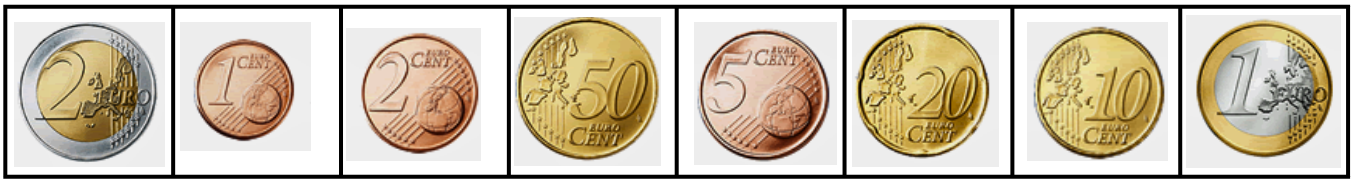

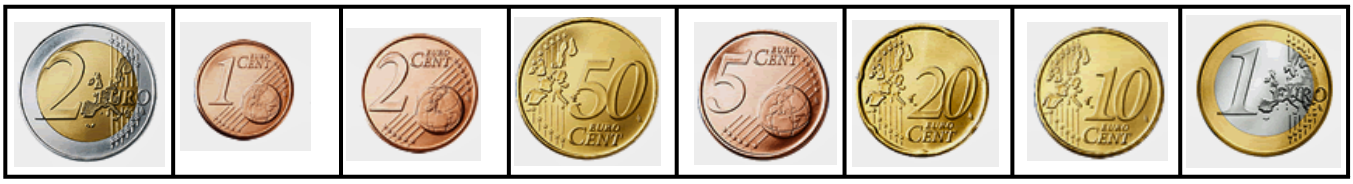

bijlage voor knip en plak I kleur

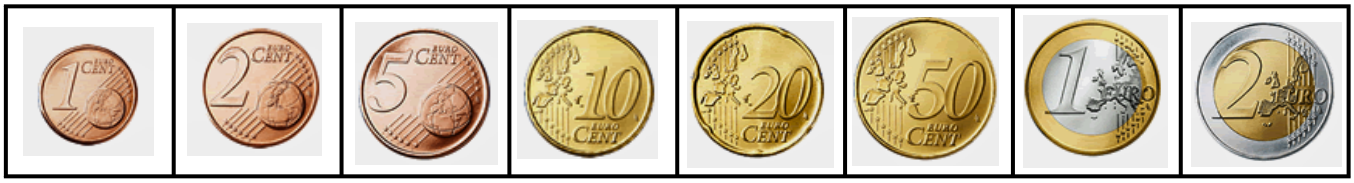

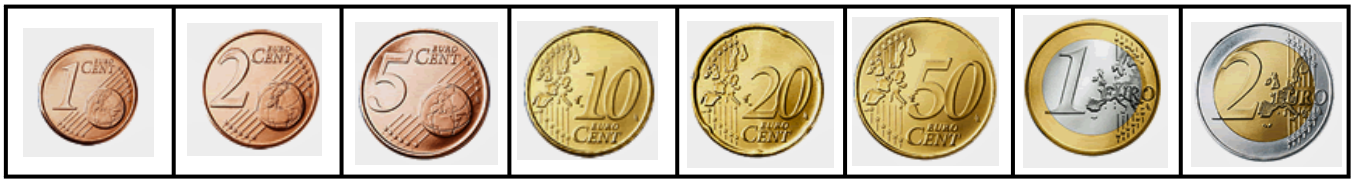

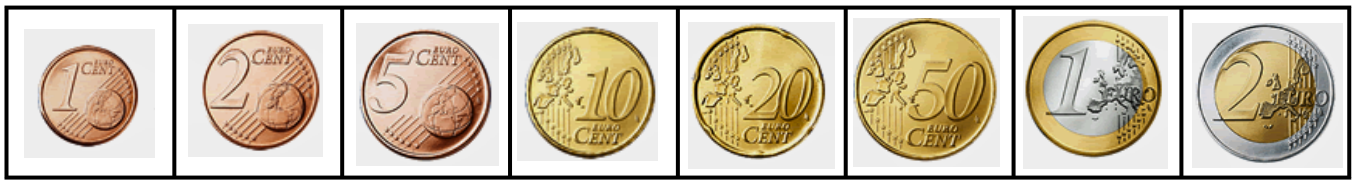

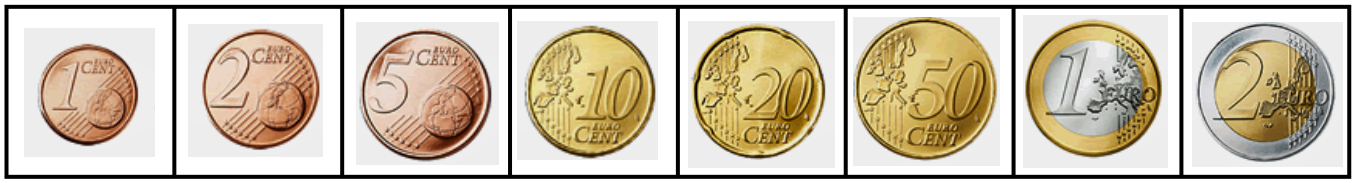

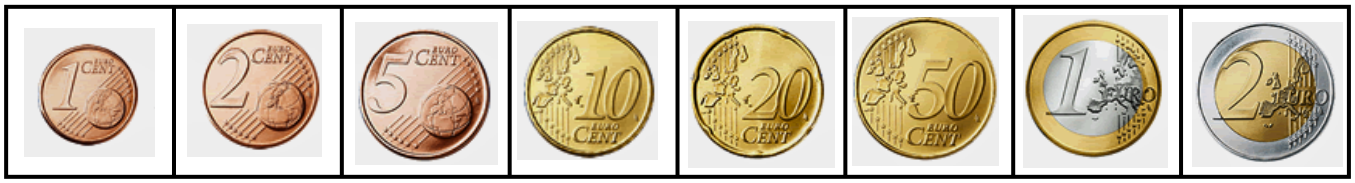

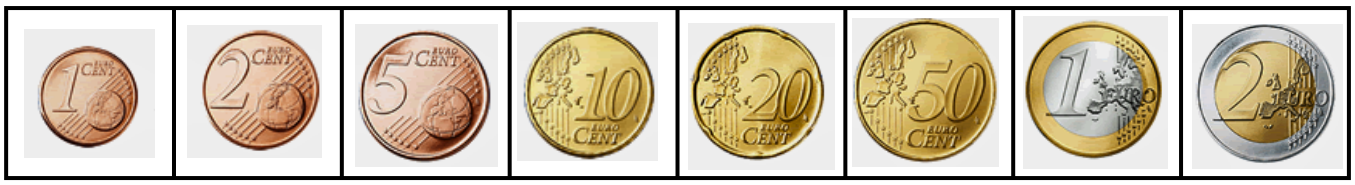

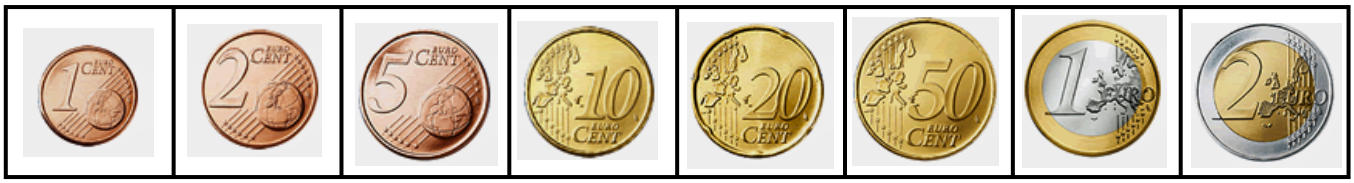

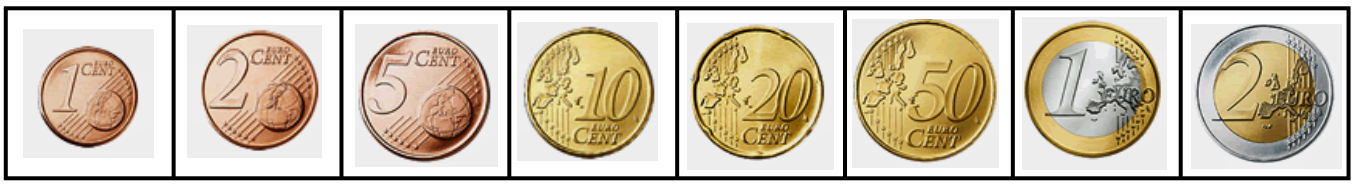